

Easter

Math

$1 + 4$

$=$

$-$

$2 + 5$

$=$

$-$

$3 + 6$

$=$

$-$

$4 + 7$

$=$

$-$

$5 + 8$

$=$

$-$

$6 + 9$


$=$

$-$

$7 + 0$



$=$

$-$

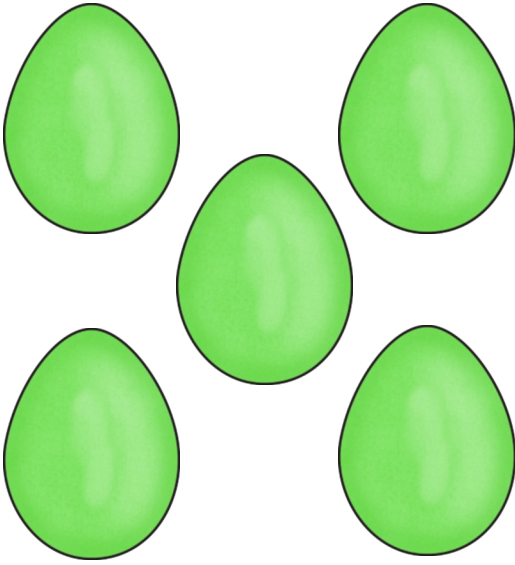


Fill in the missing number.


2		4	5		7
3	4	5		7	8
0	1		3	4	
5	6	7		9	
1	2			5	6
3					8



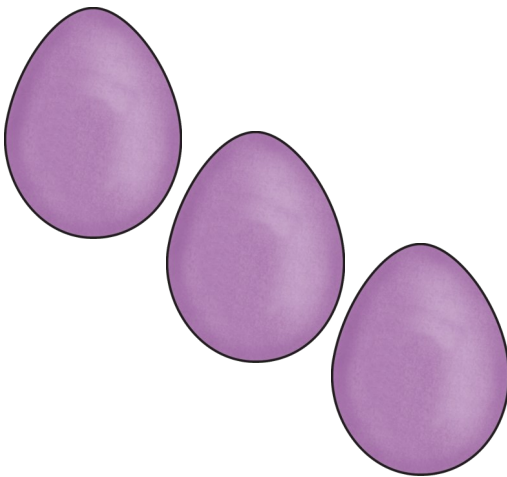
How many eggs are there? Circle the number of eggs.




3	4	5
---	---	---





1	2	3
---	---	---




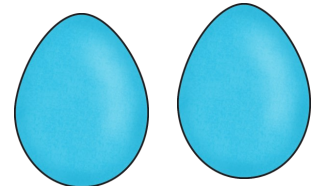

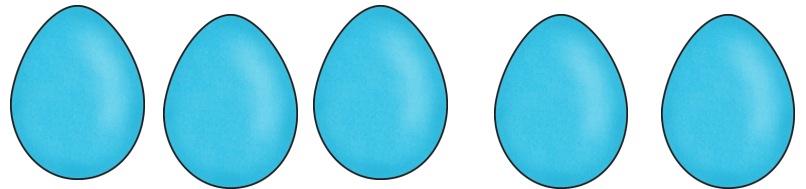






2	3	4
---	---	---




4	5	6
---	---	---



How many eggs are there? Draw a line to match the eggs to the number.





Number the eggs. Start with 1 and end with 25.

